Please write clearly in block capitals.

Centre number | | | | | | Candidate number | | | | |

Surname _____

Forename(s) _____

Candidate signature _____
I declare this is my own work.

AS
PSYCHOLOGY

Paper 2 Psychology in Context

Thursday 14 May 2020 Afternoon Time allowed: 1 hour 30 minutes

Materials
For this paper you may use:
- a calculator.

Instructions
- Use black ink or black ball-point pen.
- Fill in the boxes at the top of this page.
- Answer **all** questions.
- You must answer the questions in the spaces provided. Do **not** write outside the box around each page or on blank pages.
- If you need extra space for your answer(s), use the lined pages at the end of this book. Write the question number against your answer(s).
- Do all rough work in this book. Cross through any work you do not want to be marked.

Information
- The marks for questions are shown in brackets.
- The maximum mark for this paper is 72.
- You will be assessed on your ability to:
  – use good English
  – organise information clearly
  – use specialist vocabulary where appropriate.

For Examiner's Use	
Section	Mark
A	
B	
C	
TOTAL	

Do not write outside the box

Section A

Approaches in Psychology

Answer **all** questions in this section.

0 1 Outline Wundt's method of introspection.

[3 marks]

0 2

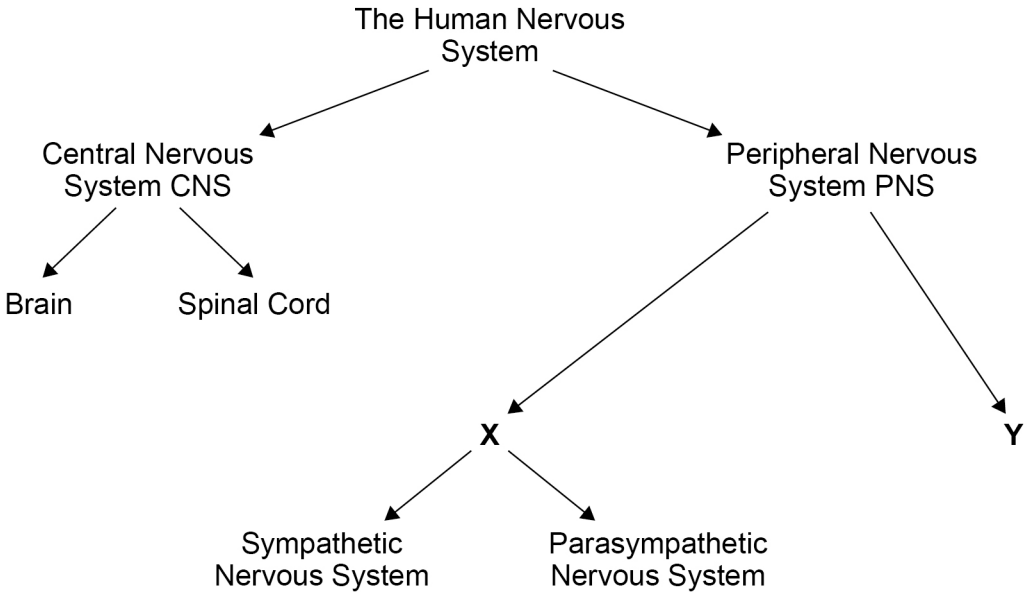

Figure 1 Divisions of the nervous system

Figure 1 shows the divisions of the nervous system.

0 2 . 1 Name the division of the nervous system labelled **X** in **Figure 1**.

[1 mark]

Do not write outside the box

0 2 . 2 Name the division of the nervous system labelled **Y** in **Figure 1**. Explain the action of this part of the nervous system.

[3 marks]

0 3 Carissa has just started learning to knit and she watches carefully when her aunt is knitting. She thinks about how her aunt holds the needles and how she pulls the wool through her fingers. Carissa wonders if she can do the same with her needles and wool. She tries to copy her aunt's actions as she wants her knitting to be neat and accurate.

Referring to Carissa's experiences, explain the role of mediational processes in learning.

[4 marks]

Do not write outside the box

0 4 A teacher investigated the effects of operant conditioning using two separate groups of eight-year-old children:

Group A: the teacher rewarded a class of children with smiley stickers on their classwork as well as the usual ticks and comments.

Group B: the teacher rewarded a different class of children with only the usual ticks and comments on their classwork.

After two weeks, the teacher calculated the average classwork score for the children in **Group A** and the average classwork score for the children in **Group B**.

The results are in **Table 1**.

Table 1 Average classwork score for Group A and Group B

Group A Stickers	Group B No stickers
8	6

0 4 . 1 Outline **one** difference between classical conditioning and operant conditioning.

[2 marks]

0 4 . 2 Explain the type of reinforcement being used by the teacher in this investigation.

[3 marks]

Do not write outside the box

0 4 . 3 The teacher concluded that smiley stickers may not have been the only thing that caused the difference in average scores between **Group A** and **Group B**. The teacher was concerned because the children in each class were different.

Explain **one** way the teacher could change the experimental design to deal with this issue.

[2 marks]

0 5 Explain **one** assumption of the cognitive approach.

[3 marks]

0 6 Explain **one** limitation of the cognitive approach.

[3 marks]

24

Do not write outside the box

Section B

Psychopathology

Answer **all** questions in this section.

Sami describes her life:

"I am always terrified of germs and worry that my family is in danger too. I think that the meals I prepare will make them ill. I wash all the food items I can, at least three times, and I cannot touch any food with my bare hands. It takes me ages to prepare meals."

0 7 Outline **two** characteristics of obsessive-compulsive disorder. Refer to Sami in your answer.

[4 marks]

0 8 Researchers discovered a strong positive correlation between the number of therapy sessions attended by people with obsessive-compulsive disorder and their well-being ratings.

Explain why it would not be appropriate to conclude that therapy increases well-being ratings.

[2 marks]

Do not write outside the box

0 9 Stan has a phobia of lifts. He was stuck for three hours in a broken lift when he was young. He feels sick when he sees a lift and now he cannot use escalators or ride on roller coasters in case they break down. He feels calm when he uses the stairs.

How could Stan's phobia be explained using the two-process model?

[4 marks]

Extra space

1 0 Briefly outline flooding as a treatment for phobias.

[2 marks]

Turn over for the next question

Do not write outside the box

1 1 Outline and evaluate the biological approach to explaining **and/or** treating obsessive-compulsive disorder.

[12 marks]

You may use this space to plan your answer.

Do not write outside the box

Turn over ►

Do not write outside the box

Extra space

24

Do not write outside the box

Turn over for the next section

DO NOT WRITE ON THIS PAGE
ANSWER IN THE SPACES PROVIDED

Do not write outside the box

Section C

Research Methods

Answer **all** questions in this section.

Only **one** answer per question is allowed.

For each question completely fill in the circle alongside the appropriate answer.

CORRECT METHOD ● WRONG METHODS

If you want to change your answer you must cross out your original answer as shown.

If you wish to return to an answer previously crossed out, ring the answer you now wish to select as shown.

Researchers wanted to see if there was a difference in the number of students choosing to use various work spaces in the college library. Previous research findings on this topic were inconsistent.

There were three types of work space available in the library:
- single desks with a chair
- large tables with chairs
- settees with low tables.

The researchers used CCTV camera recordings of the different work space areas taken over three days. From each day, they analysed two hours' worth of recordings from the morning and two hours' worth of recordings from the afternoon. They noted down the number of students seen working at each of the three work spaces.

1 2 Should the hypothesis for this observation be directional or non-directional?

Explain your answer.

[2 marks]

Do not write outside the box

1 3 Which **two** of the following procedures did the researchers use in this study?

Shade **two** boxes.

[2 marks]

A Controlled observation ⬭

B Event sampling ⬭

C Natural experiment ⬭

D Naturalistic observation ⬭

E Random sampling ⬭

1 4 Explain why watching students covertly should reduce demand characteristics in this study.

[2 marks]

_____

_____

_____

_____

_____

_____

Turn over for the next question

Do not write outside the box

The results of the library study are shown in **Table 2**.

Table 2 Total number of students working in each work space

	Single desks with a chair	Large tables with chairs	Settees with low tables
Morning	34	22	120
Afternoon	37	23	183

1 5 Summarise the findings of this study using the data in **Table 2**.

[4 marks]

Extra space

Do not write outside the box

Students who were in the library over the three-day period were asked to complete a questionnaire about their work space use.

The questionnaire contained only closed questions.

1 6 Explain **one** way in which using open questions, in addition to closed questions, might improve the questionnaire.

[2 marks]

Question 4 on the questionnaire was 'Which of the following work spaces do you use most often in the library?'

The results for question 4 are shown in **Table 3** below.

Table 3 Responses to question 4

Question 4 options	Total responses
working at a single desk with a chair	310
working at a large table with chairs	78
working on a settee with low tables	31

Table 3 includes only the responses of students whose data was analysed in the first part of the study.

1 7 Compare the results given in **Table 2** with those seen in **Table 3**.

What conclusion could now be made from these two sets of data? Explain your answer.

[4 marks]

Do not write outside the box

1 8 The researchers observed recordings of students in the library and obtained questionnaire responses from students in their investigations into workspace use.

Briefly explain ethical issues that the researchers involved in these studies of student behaviour should have considered.

[4 marks]

In a final, follow-up study, the researchers wanted to know if there was a difference in the type of work students engaged in at each of the three workspaces. Again, they conducted an observation study using CCTV recording.

Before the observation could begin the researchers needed to operationalise the behavioural category 'type of work'.

1 9 Explain what is meant by operationalisation and suggest **two** ways in which 'type of work' could be operationalised.

[4 marks]

24

END OF QUESTIONS

Do not write outside the box

There are no questions printed on this page

DO NOT WRITE ON THIS PAGE
ANSWER IN THE SPACES PROVIDED

Do not write outside the box

Question number	**Additional page, if required.** **Write the question numbers in the left-hand margin.**

Do not write outside the box

Question number	**Additional page, if required.** **Write the question numbers in the left-hand margin.**

Do not write outside the box

Question number	**Additional page, if required.** **Write the question numbers in the left-hand margin.**

Copyright information

For confidentiality purposes, all acknowledgements of third-party copyright material are published in a separate booklet. This booklet is published after each live examination series and is available for free download from www.aqa.org.uk.

Permission to reproduce all copyright material has been applied for. In some cases, efforts to contact copyright-holders may have been unsuccessful and AQA will be happy to rectify any omissions of acknowledgements. If you have any queries please contact the Copyright Team.

Copyright © 2020 AQA and its licensors. All rights reserved.